OBLIQUE PROJECTION

WORLD ASSOCIATION OF TECHNOLOGY TEACHERS https://www.facebook.com/groups/254963448192823/ technologystudent.com © 2024 V.Ryan © 2024

QUESTION

1. COMPLETE THE OBLIQUE PROJECTION OF THE ALUMINIUM CASTING SHOWN BELOW.
2. IN THE BLUE BOX, DRAW YOUR OWN DESIGN OF A 'CASTING'. IT MUST INCLUDE A HOLE / CURVE(S)

HELPFUL LINK

SCALE 2:1

HELPFUL LINK:
https://technologystudent.com/despro_3/oblique6.html

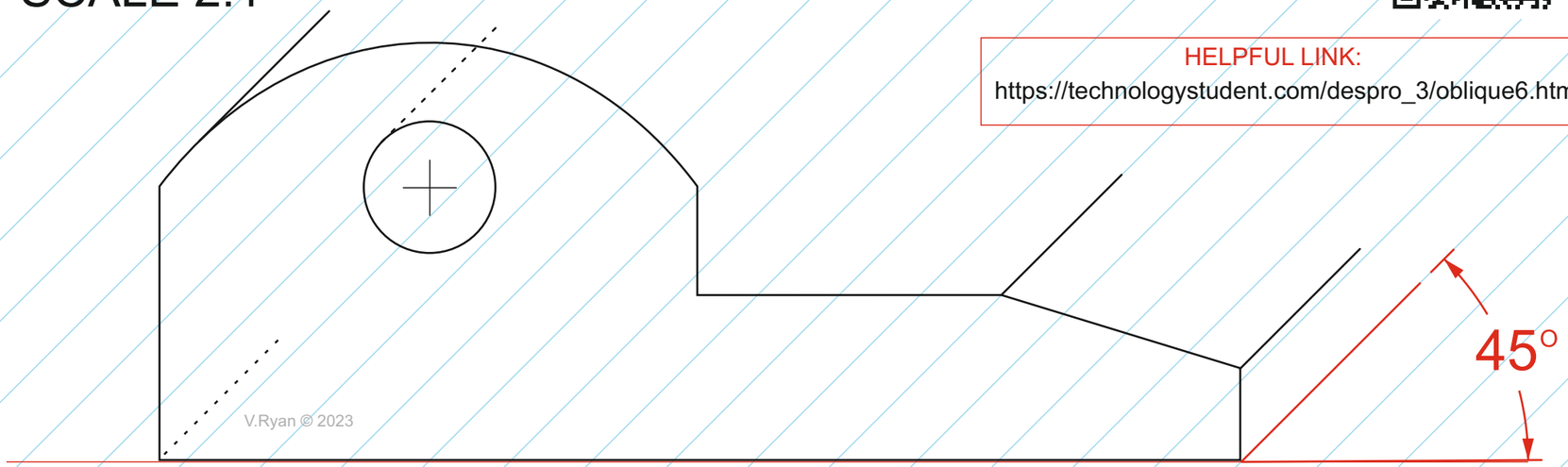

3D DRAWING
(not to scale)

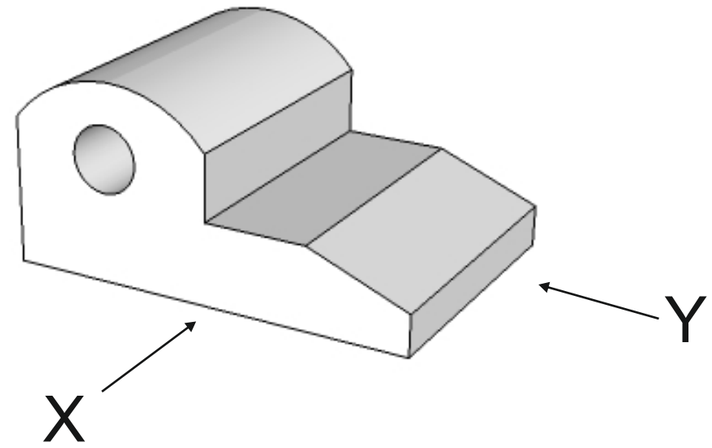

DIMENSIONS
(not to scale)

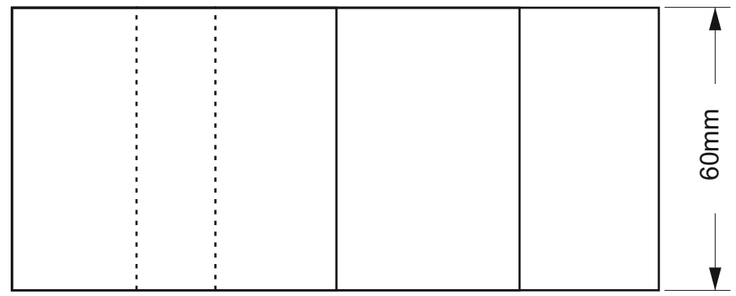

PLAN VIEW

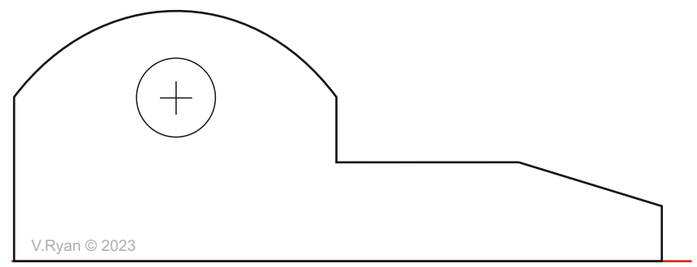

FRONT VIEW