THIRD ANGLE ORTHOGRAPHIC DRAWING

WORLD ASSOCIATION OF TECHNOLOGY TEACHERS https://www.facebook.com/groups/254963448192823/ technologystudent.com © 2023 V.Ryan © 2023

EXERCISE BOOK THREE

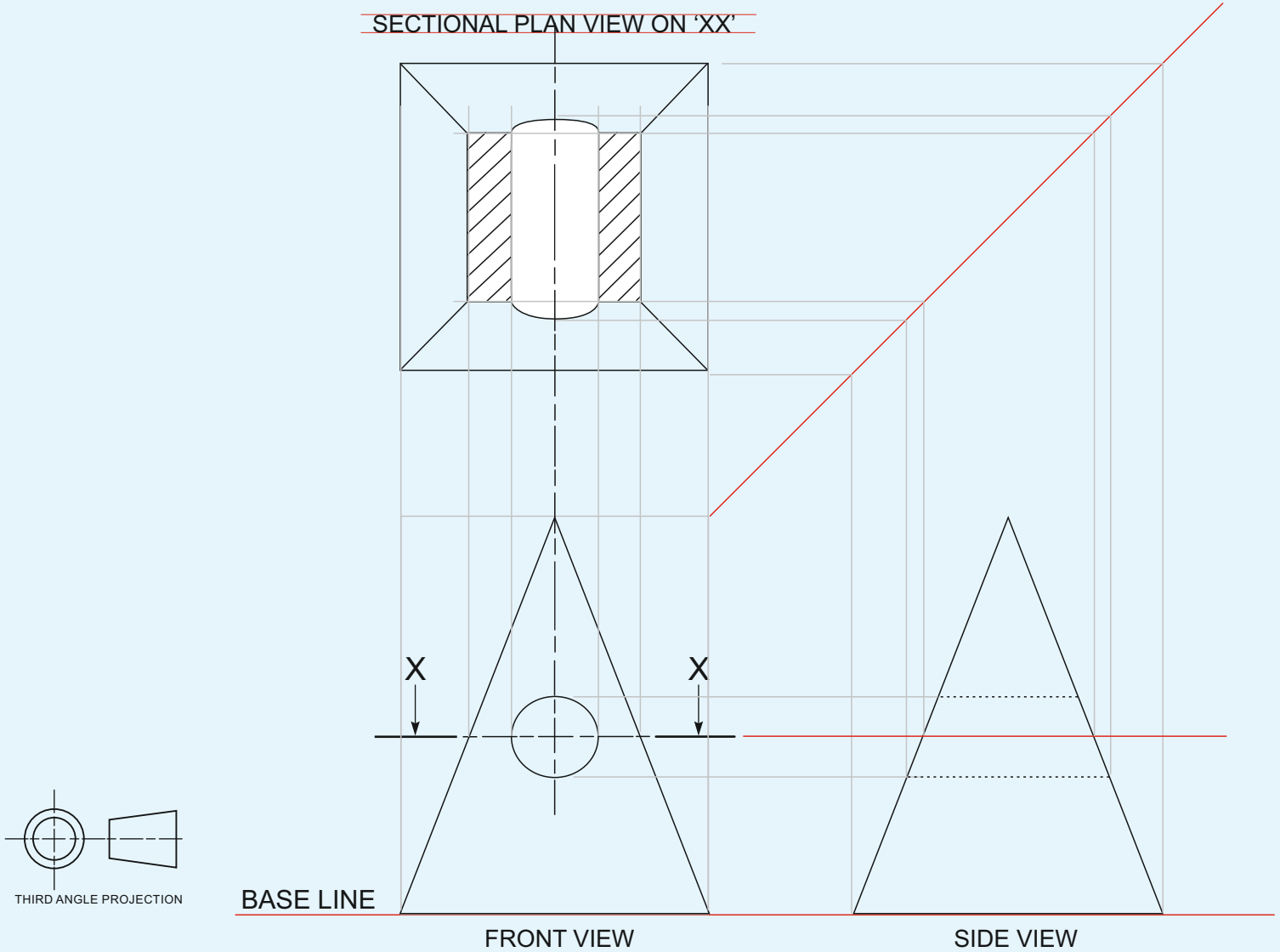

WORLD ASSOCIATION OF TECHNOLOGY TEACHERS https://www.facebook.com/groups/254963448192823/ technologystudent.com © 2023 V.Ryan © 2023

THIRD ANGLE ORTHOGRAPHIC DRAWING

WORLD ASSOCIATION OF TECHNOLOGY TEACHERS https://www.facebook.com/groups/254963448192823/ technologystudent.com © 2023 V.Ryan © 2023

HELPFUL LINK: https://technologystudent.com/despro_3/sectional1.html

COMPLETE THE THREE VIEWS OF THE SOLID OBJECT SHOWN BELOW, INCLUDING A SECTIONAL END VIEW ON 'AA'.

HELPFUL LINK

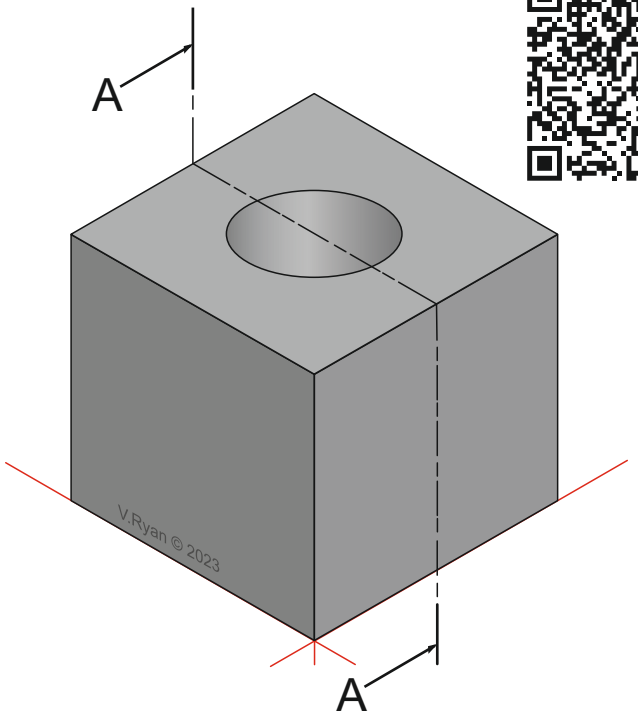

PLEASE ESTIMATE ALL MEASUREMENTS

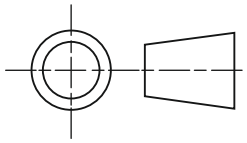

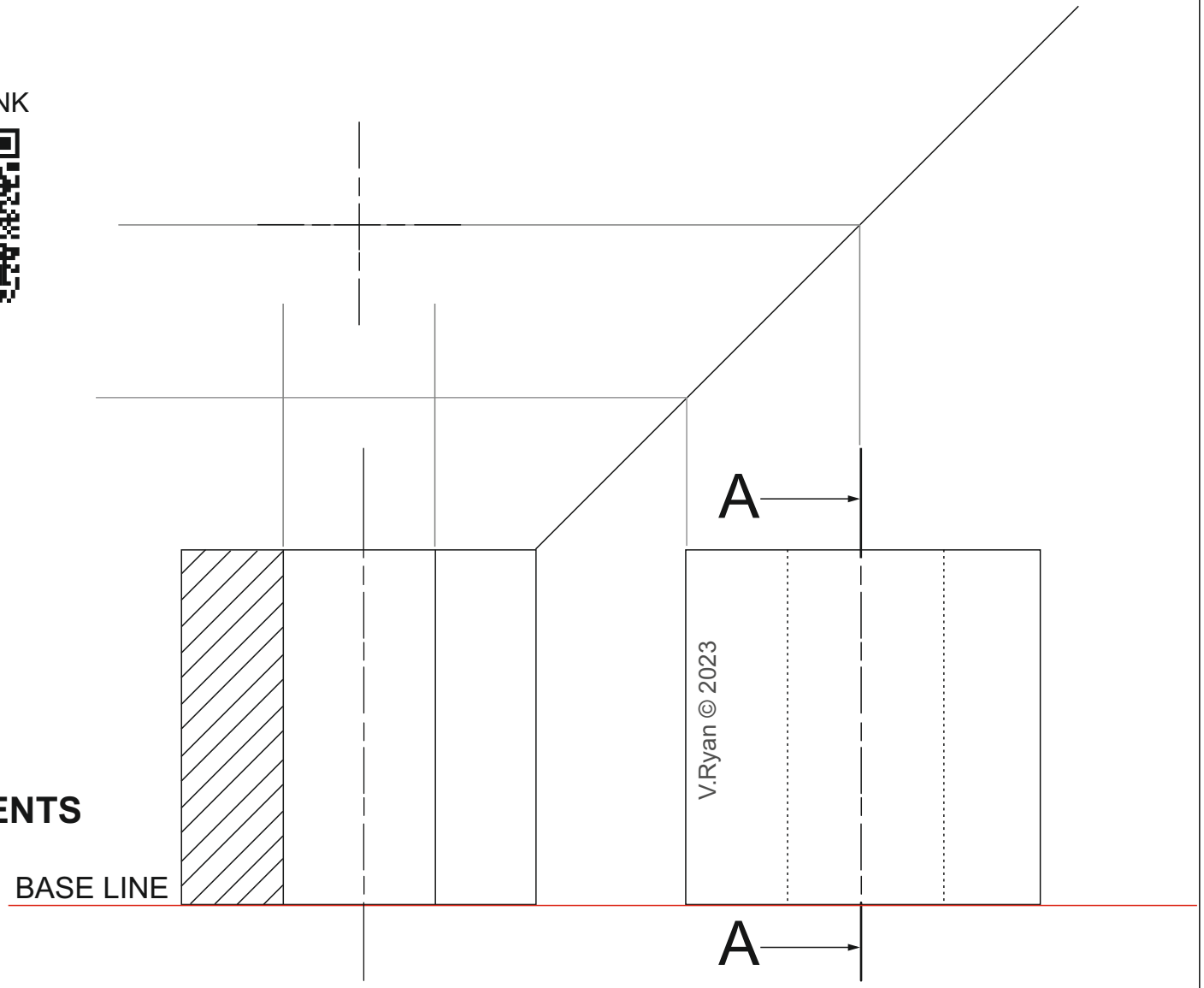

THIRD ANGLE PROJECTION

ORTHOGRAPHIC SECTIONAL VIEW

(THIRD ANGLE PROJECTION)

SECTIONAL END VIEW ON 'AA'

THIRD ANGLE ORTHOGRAPHIC DRAWING

WORLD ASSOCIATION OF TECHNOLOGY TEACHERS https://www.facebook.com/groups/254963448192823/ technologystudent.com © 2023 V.Ryan © 2023

HELPFUL LINK: https://technologystudent.com/despro_3/sectional2.html

COMPLETE THE THREE VIEWS OF THE SOLID OBJECT SHOWN BELOW, INCLUDING A SECTIONAL END VIEW ON 'AA'.

HELPFUL LINK

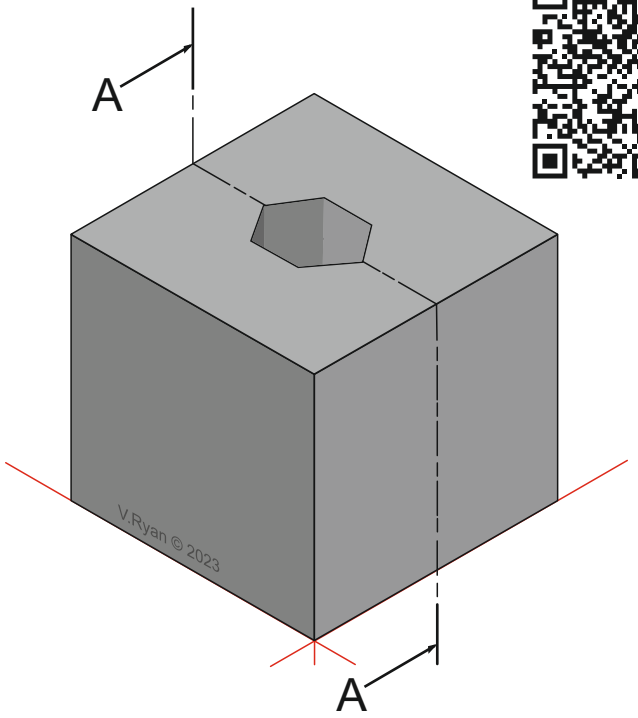

PLEASE ESTIMATE ALL MEASUREMENTS

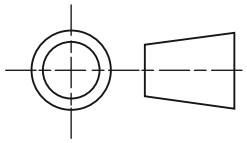

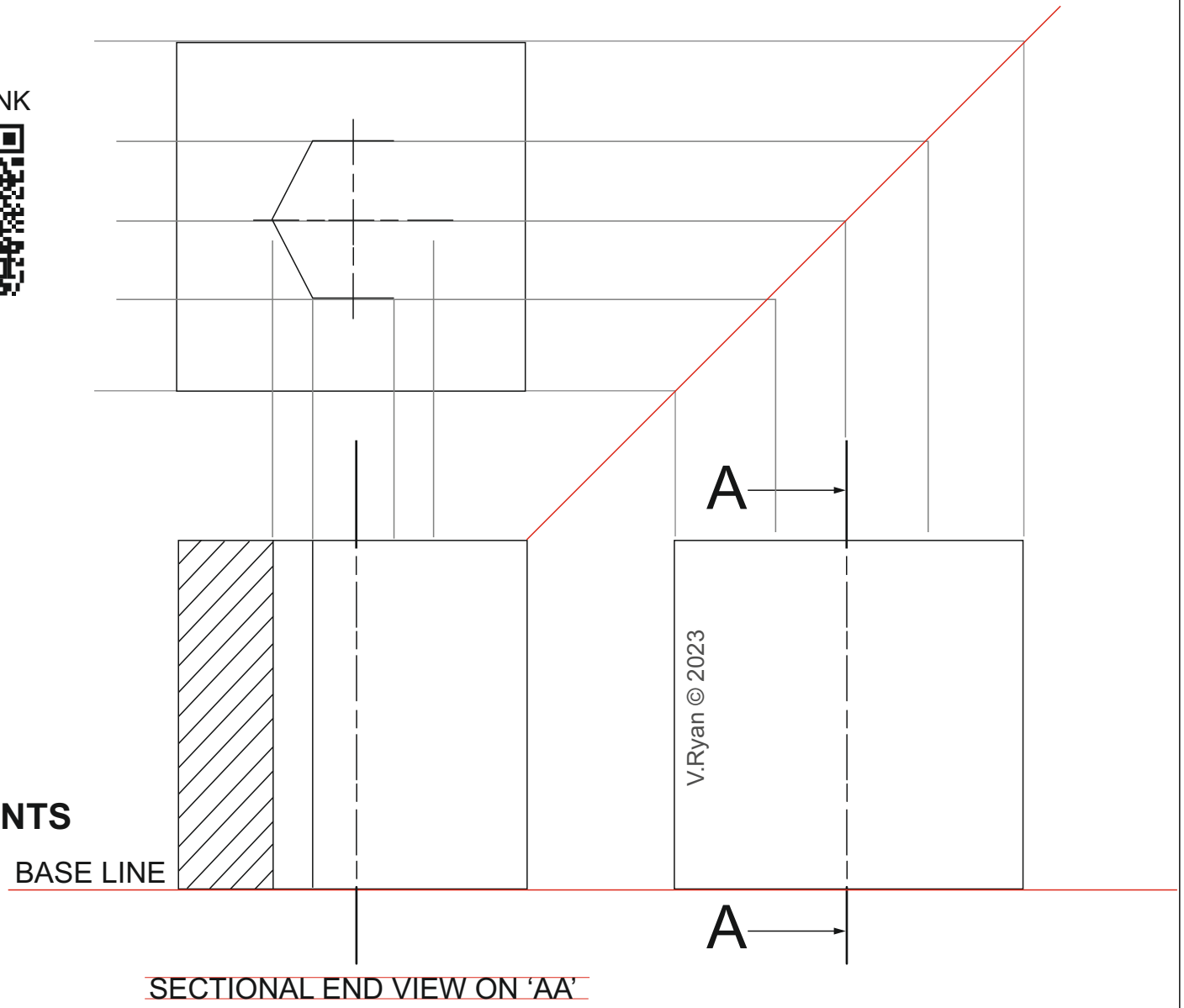

THIRD ANGLE PROJECTION

ORTHOGRAPHIC SECTIONAL VIEW

(THIRD ANGLE PROJECTION)

THIRD ANGLE ORTHOGRAPHIC DRAWING

WORLD ASSOCIATION OF TECHNOLOGY TEACHERS https://www.facebook.com/groups/254963448192823/ technologystudent.com © 2023 V.Ryan © 2023

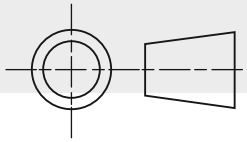

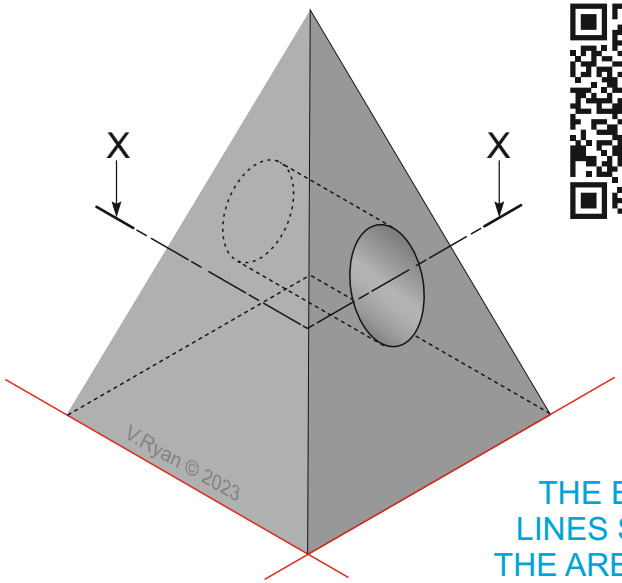

COMPLETE THE THREE VIEWS OF THE SQUARE PYRAMID SHOWN OPPOSITE, INCLUDING A SECTIONAL PLAN VIEW ON 'XX'.

HELPFUL LINK: https://technologystudent.com/despro_3/sectional3.html

SQUARE PYRAMID

HELPFUL LINK

THE BLUE LINES SHOW THE AREA THAT HAS BEEN CUT AWAY / REMOVED.

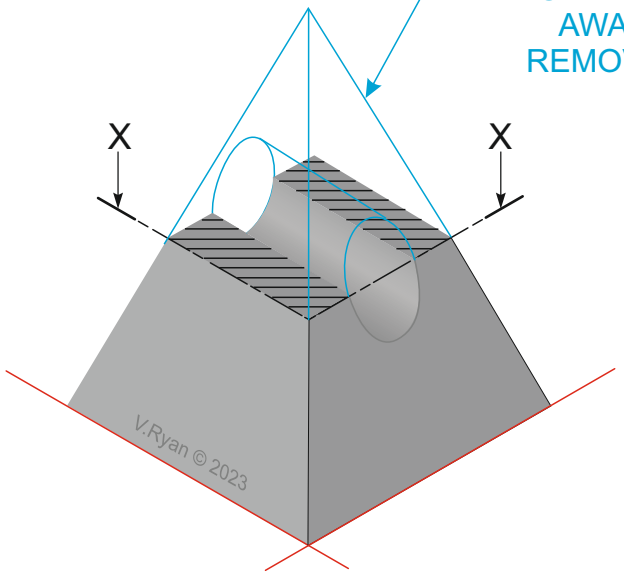

SECTIONAL PLAN VIEW ON 'XX'

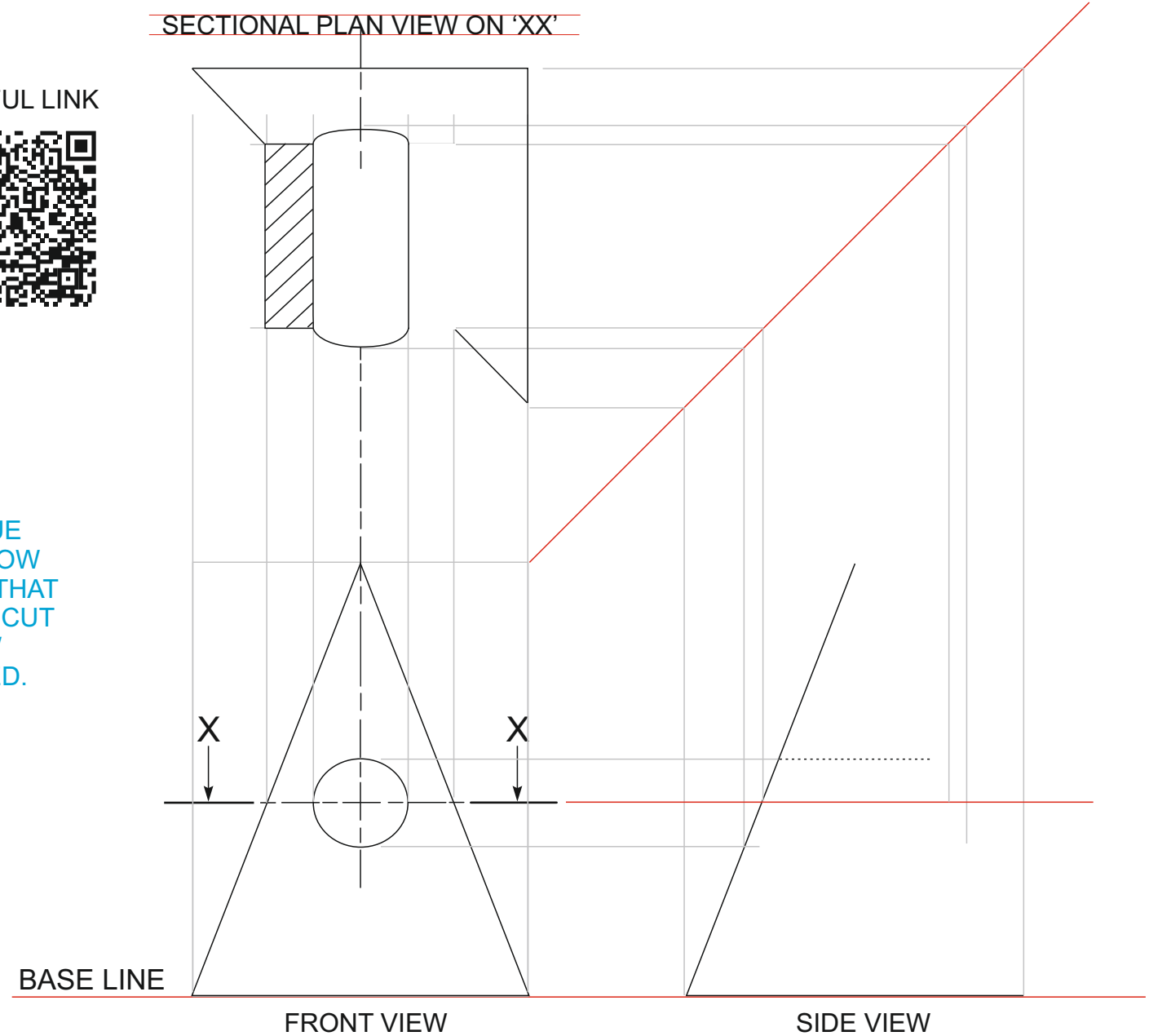

SECTIONAL VIEWS - THIRD ANGLE ORTHOGRAPHIC DRAWING

WORLD ASSOCIATION OF TECHNOLOGY TEACHERS https://www.facebook.com/groups/254963448192823/ technologystudent.com © 2023 V.Ryan © 2023

HELPFUL LINK: https://technologystudent.com/despro_3/sectional4.html

COMPLETE THE THREE VIEWS OF THE BLOCK AND BOLT SHOWN BELOW, INCLUDING THE SECTIONAL FRONT VIEW

ADD SIX DIMENSIONS

HELPFUL LINK

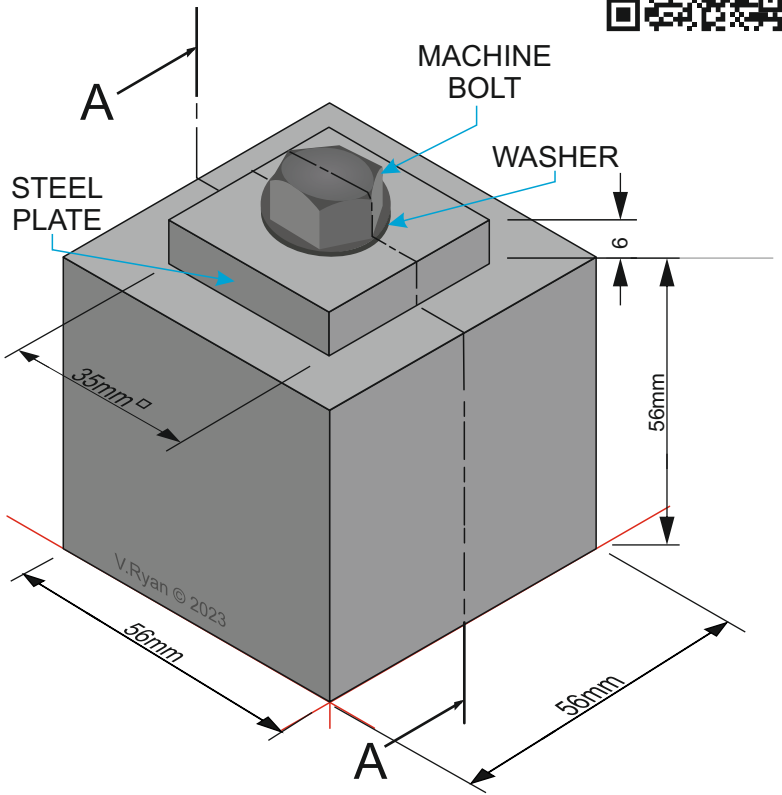

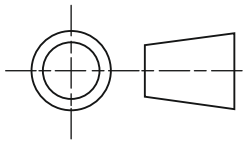

THIRD ANGLE PROJECTION

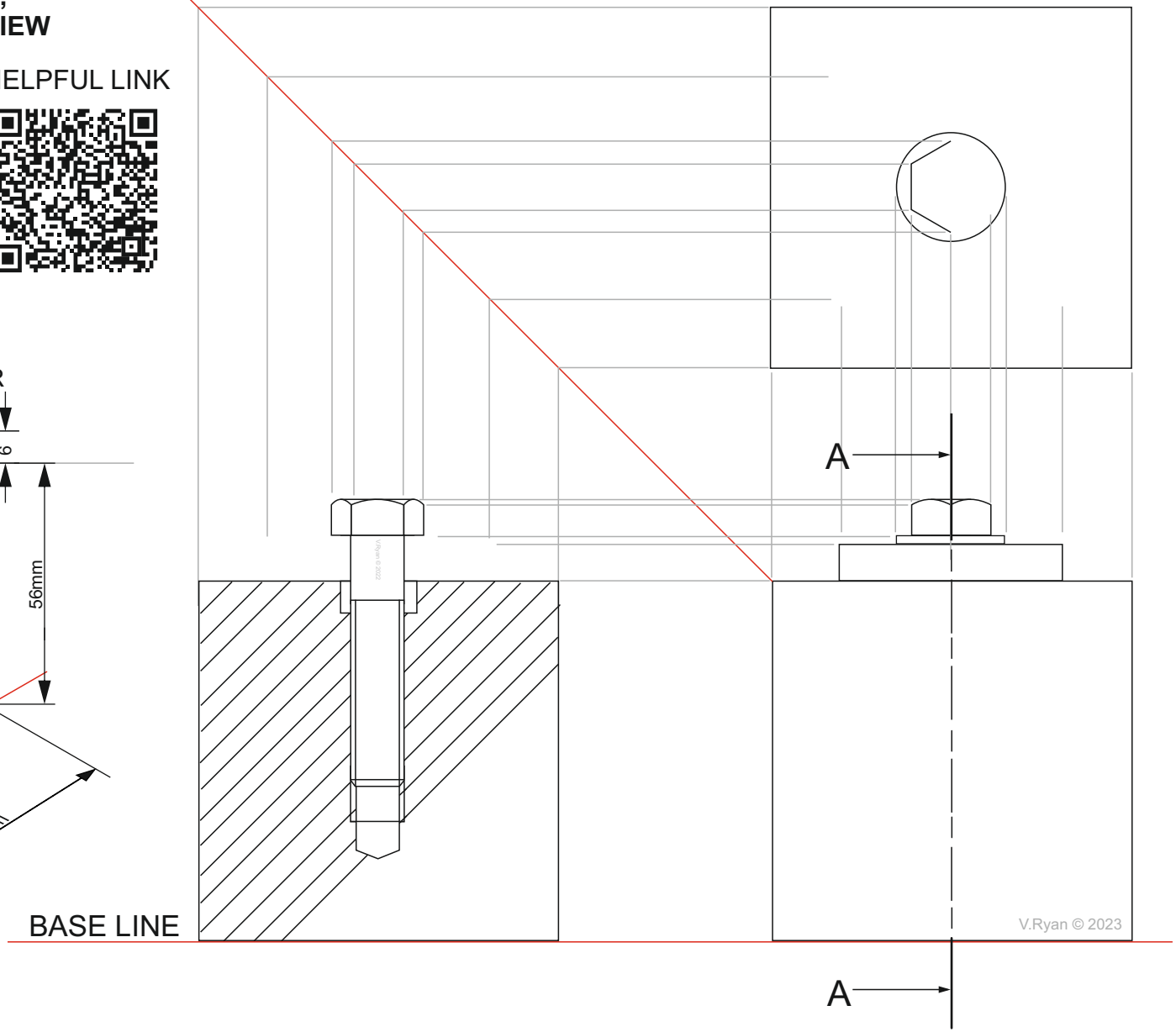

SECTIONAL VIEWS - THIRD ANGLE ORTHOGRAPHIC DRAWING

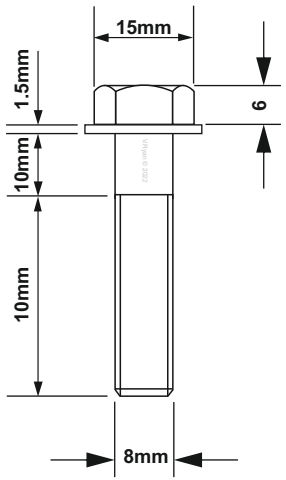

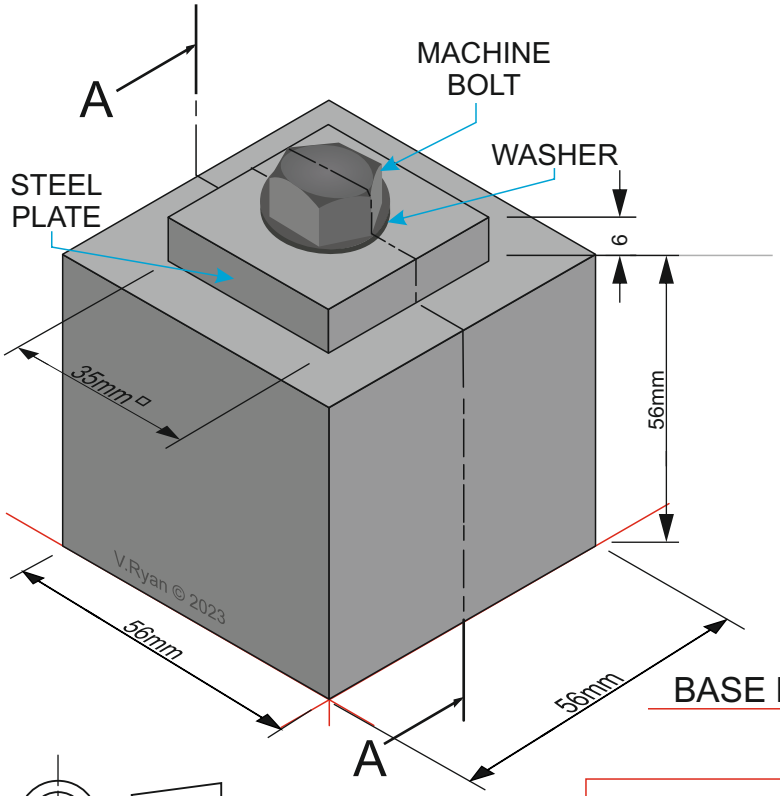

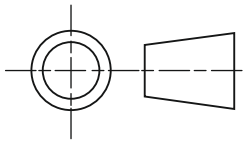

DRAW THE SECTIONAL FRONT VIEW, SIDE AND PLAN VIEWS OF THE BLOCK AND BOLT. FOLLOW THE DIMENSIONS SHOWN BELOW. WHERE NECESSARY, ESTIMATE MEASUREMENTS.

ADD SIX DIMENSIONS TO YOUR COMPLETED ORTHOGRAPHIC DRAWING

THIRD ANGLE PROJECTION

HELPFUL LINK: https://technologystudent.com/despro_3/sectional4.html

HELPFUL LINK

SECTIONAL VIEWS - THIRD ANGLE ORTHOGRAPHIC DRAWING

WORLD ASSOCIATION OF TECHNOLOGY TEACHERS https://www.facebook.com/groups/254963448192823/ technologystudent.com © 2023 V.Ryan © 2023

HELPFUL LINK: https://technologystudent.com/despro_3/sectional5.html

COMPLETE THE THREE VIEWS OF THE CAST ALUMINIUM BRACKET SHOWN BELOW. INCLUDING THE SECTIONAL FRONT VIEW.

ADD SIX DIMENSIONS

HELPFUL LINK

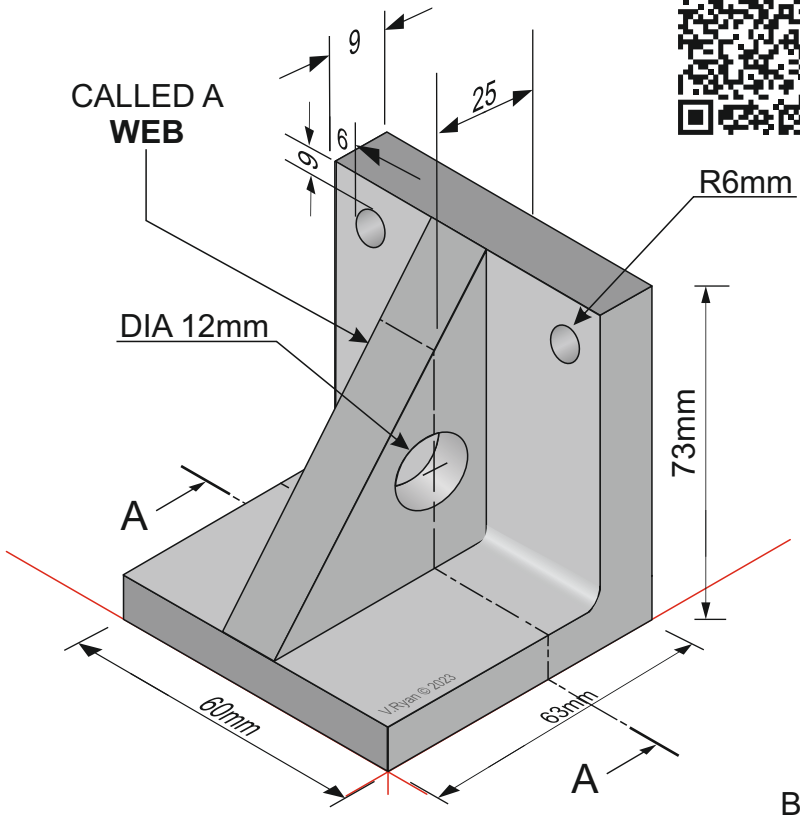

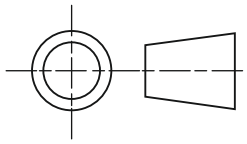

THIRD ANGLE PROJECTION

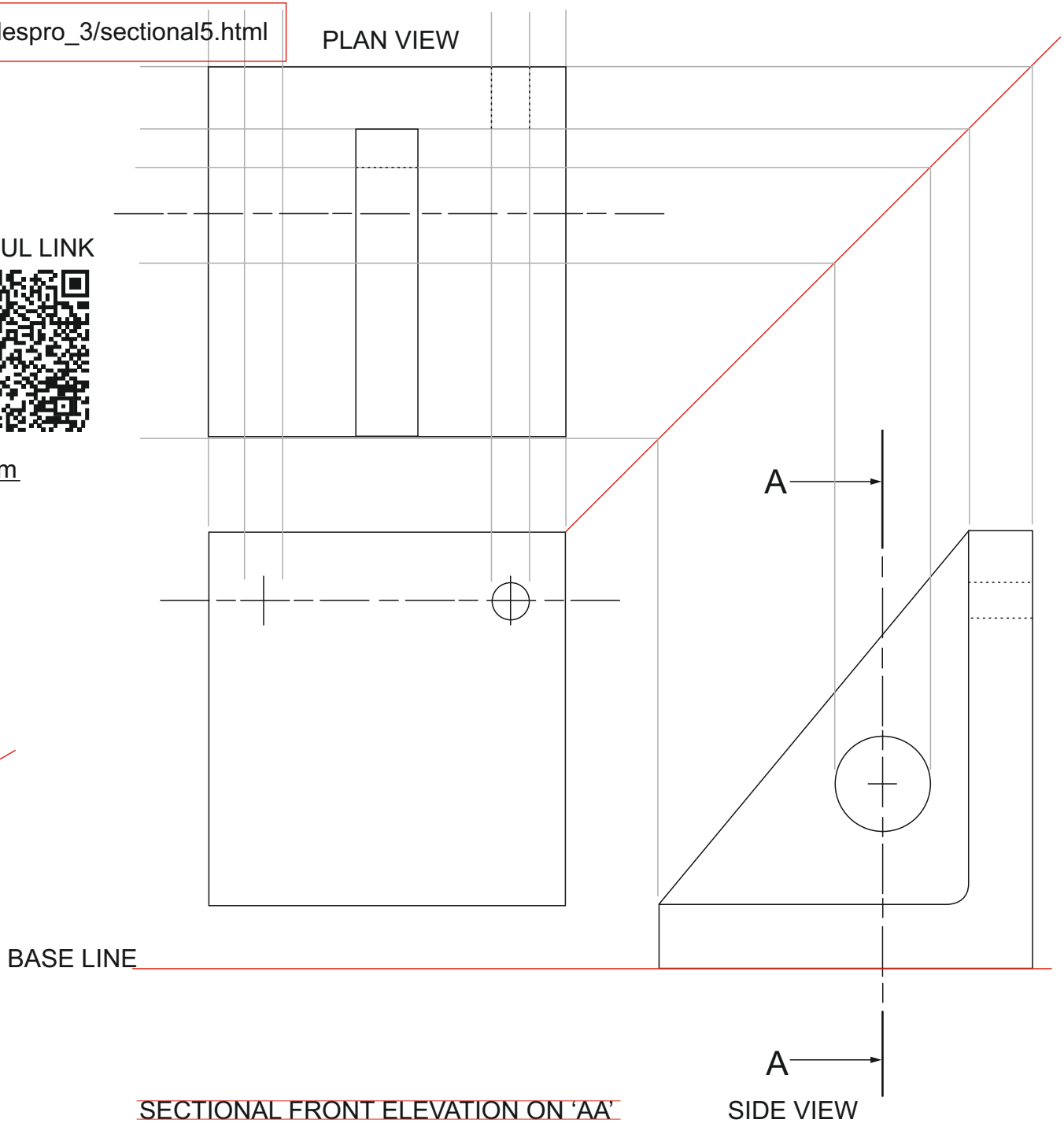

SECTIONAL VIEWS - THIRD ANGLE ORTHOGRAPHIC DRAWING

WORLD ASSOCIATION OF TECHNOLOGY TEACHERS https://www.facebook.com/groups/254963448192823/ technologystudent.com © 2023 V.Ryan © 2023

HELPFUL LINK: https://technologystudent.com/despro_3/sectional5.html

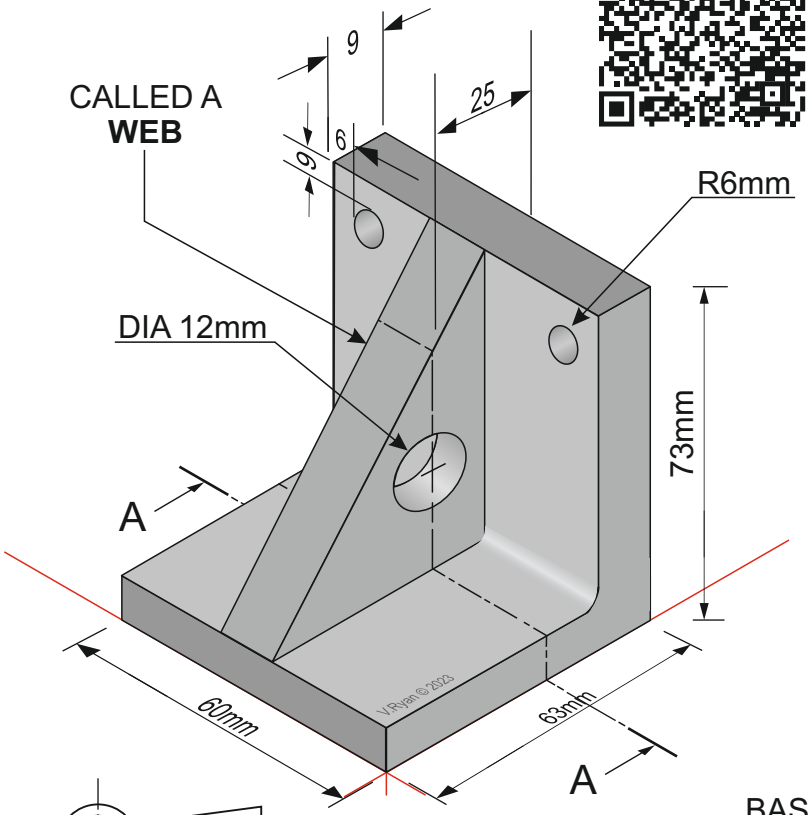

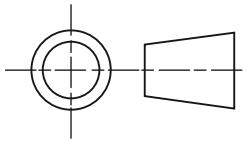

DRAW THE SECTIONAL FRONT VIEW, SIDE AND PLAN VIEWS OF THE CAST ALUMINIUM BRACKET. FOLLOW THE DIMENSIONS SHOWN BELOW. WHERE NECESSARY, ESTIMATE MEASUREMENTS.

ADD SIX DIMENSIONS TO YOUR COMPLETED ORTHOGRAPHIC DRAWING

HELPFUL LINK

THIRD ANGLE PROJECTION

BASE LINE

SECTIONAL FRONT ELEVATION ON 'AA'

SIDE VIEW

SECTIONAL VIEWS - THIRD ANGLE ORTHOGRAPHIC DRAWING

WORLD ASSOCIATION OF TECHNOLOGY TEACHERS https://www.facebook.com/groups/254963448192823/ technologystudent.com © 2023 V.Ryan © 2023

COMPLETE THE SECTIONAL SIDE VIEW AND ALSO THE FRONT VIEW OF THE CAST ALUMINIUM BRACKET.
FOLLOW THE DIMENSIONS SHOWN OPPOSITE. WHERE NECESSARY, ESTIMATE MEASUREMENTS.

ADD SIX DIMENSIONS TO YOUR COMPLETED ORTHOGRAPHIC DRAWING

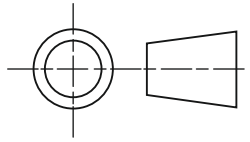

THIRD ANGLE PROJECTION

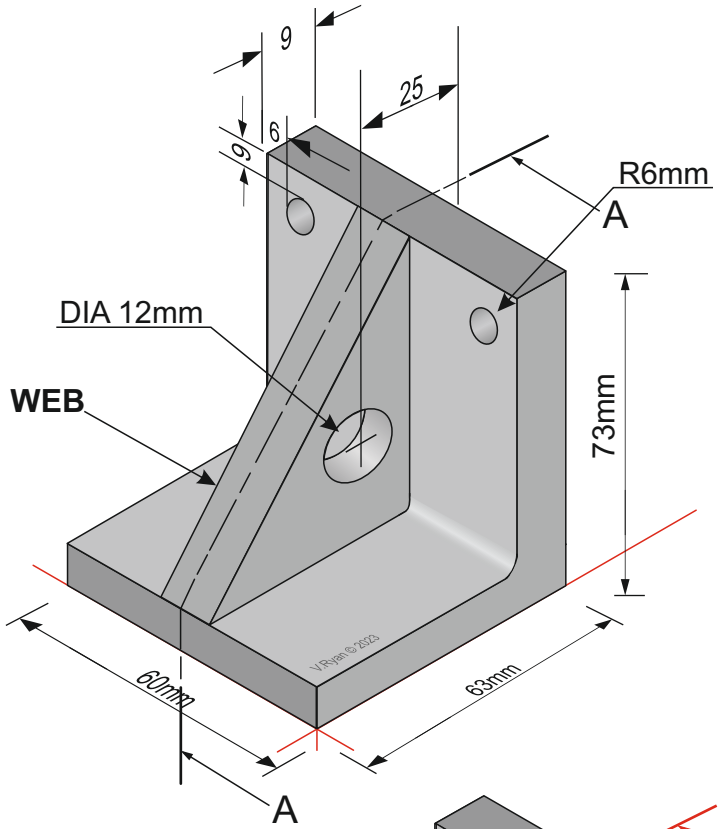

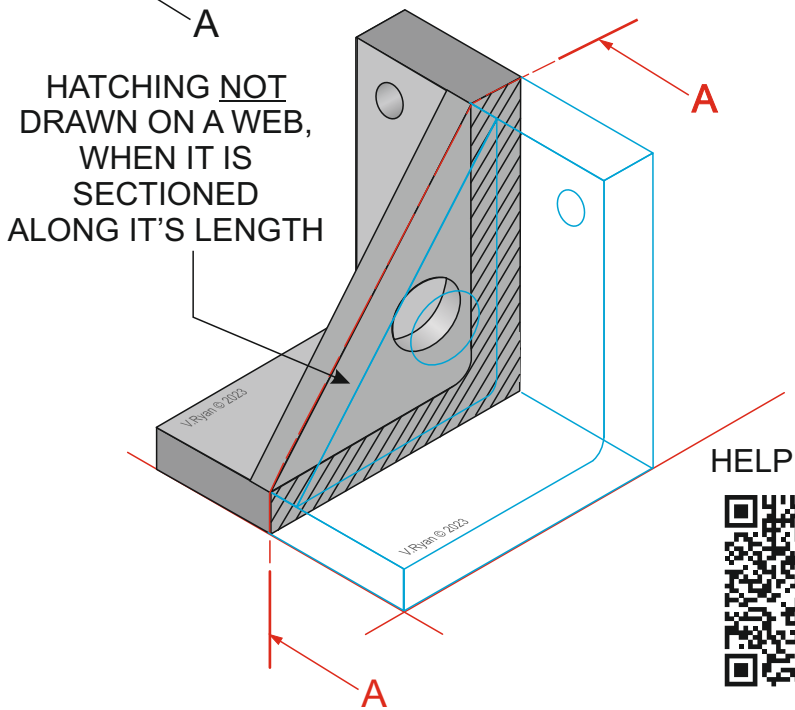

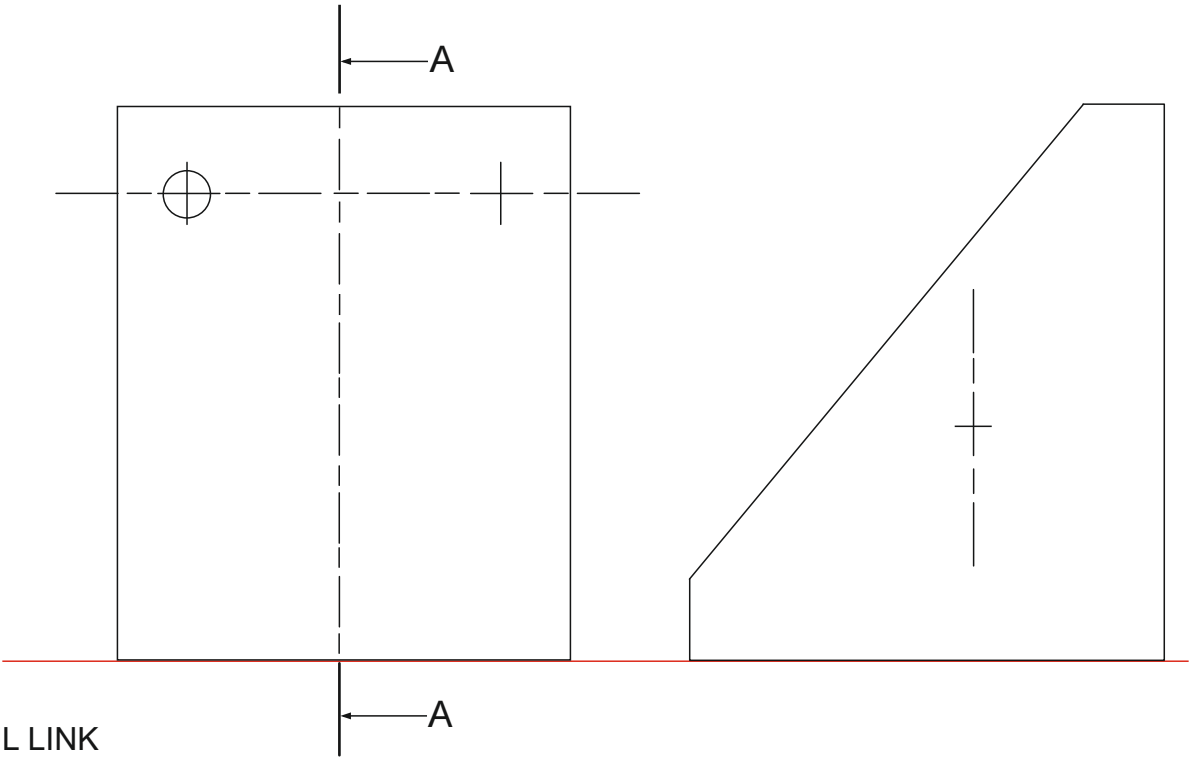

FRONT VIEW

SECTIONAL SIDE ELEVATION ON 'AA'

HELPFUL LINK

HELPFUL LINK: https://technologystudent.com/despro_3/sectional6.html

SECTIONAL VIEWS - THIRD ANGLE ORTHOGRAPHIC DRAWING

WORLD ASSOCIATION OF TECHNOLOGY TEACHERS https://www.facebook.com/groups/254963448192823/ technologystudent.com © 2023 V.Ryan © 2023

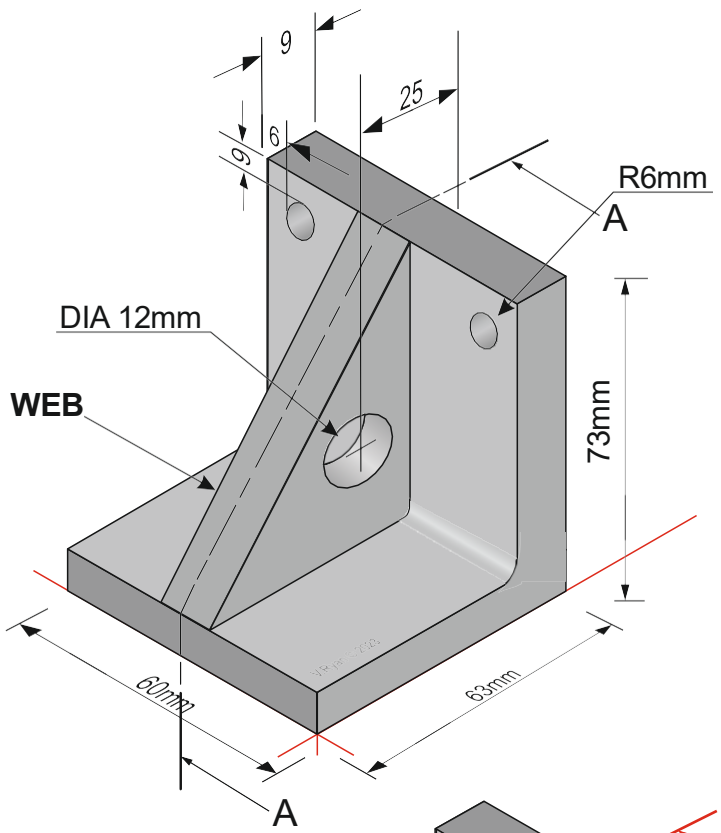

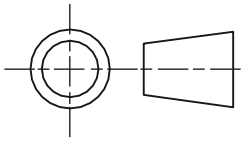

DRAW THE SECTIONAL SIDE VIEW AND ALSO THE FRONT VIEW OF THE CAST ALUMINIUM BRACKET.
FOLLOW THE DIMENSIONS SHOWN OPPOSITE. WHERE NECESSARY, ESTIMATE MEASUREMENTS.

ADD SIX DIMENSIONS TO YOUR COMPLETED ORTHOGRAPHIC DRAWING

THIRD ANGLE PROJECTION

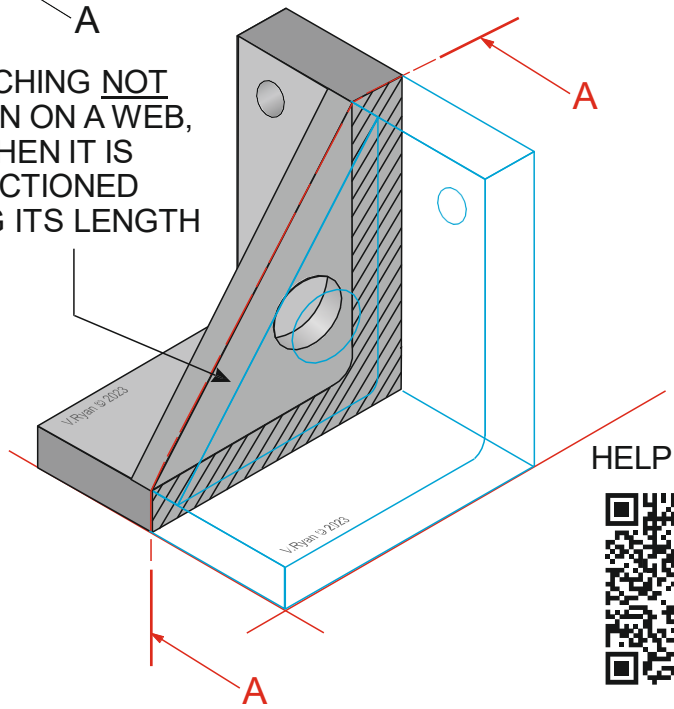

HATCHING NOT DRAWN ON A WEB, WHEN IT IS SECTIONED ALONG ITS LENGTH

HELPFUL LINK

FRONT VIEW

SECTIONAL SIDE ELEVATION ON 'AA'

HELPFUL LINK: https://technologystudent.com/despro_3/sectional6.html