THE MICROMETER

V.Ryan © 2000 - 2009

On behalf of The World Association of Technology Teachers

W.A.T.T.

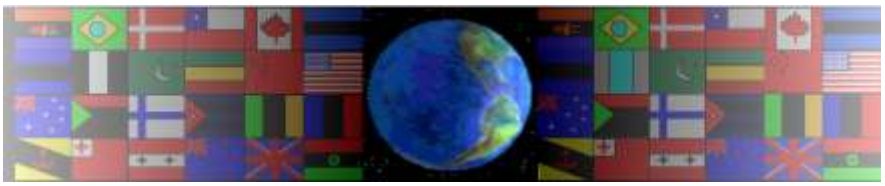

World Association of Technology Teachers

This exercise can be printed and used by teachers and students. It is recommended that you view the website (www.technologystudent.com) before attempting the design sheet .

THESE MATERIALS CAN BE PRINTED AND USED BY TEACHERS AND STUDENTS.
THEY MUST NOT BE EDITED IN ANY WAY OR PLACED ON ANY OTHER MEDIA INCLUDING WEB SITES AND INTRANETS.
NOT FOR COMMERCIAL USE.
THIS WORK IS PROTECTED BY COPYRIGHT LAW.
IT IS ILLEGAL TO DISPLAY THIS WORK ON ANY WEBSITE/MEDIA STORAGE OTHER THAN www.technologystudent.com

THE MICROMETER

V.Ryan © 2009 World Association of Technology Teachers

1.

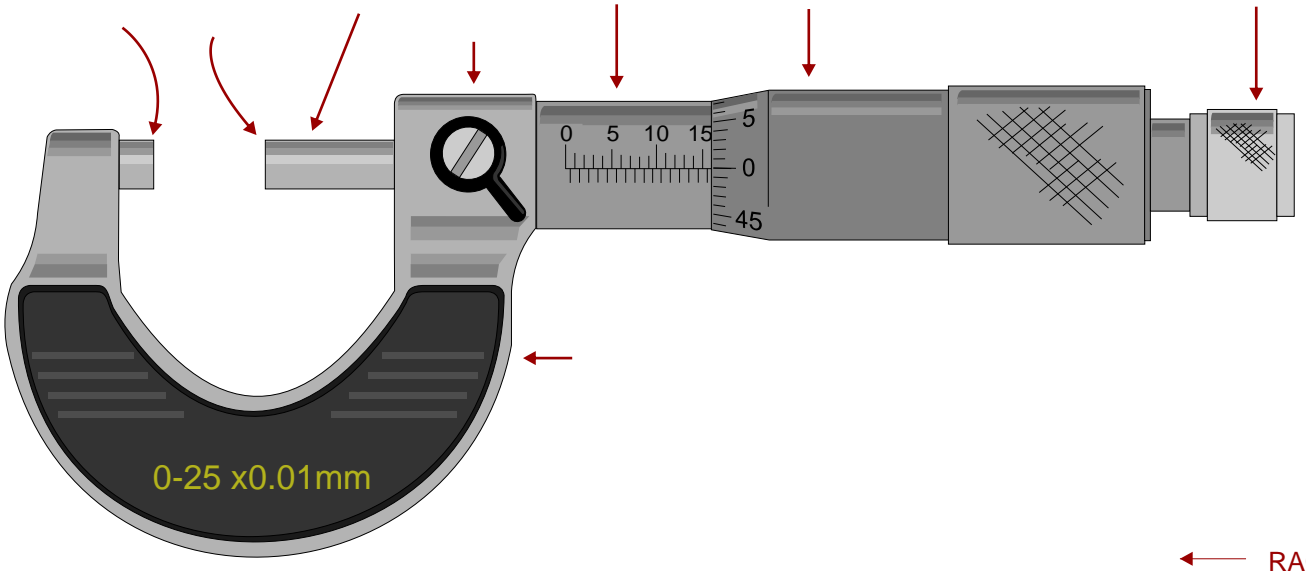

Complete the drawing of the micrometer by adding the names / labels of the various parts.

2.

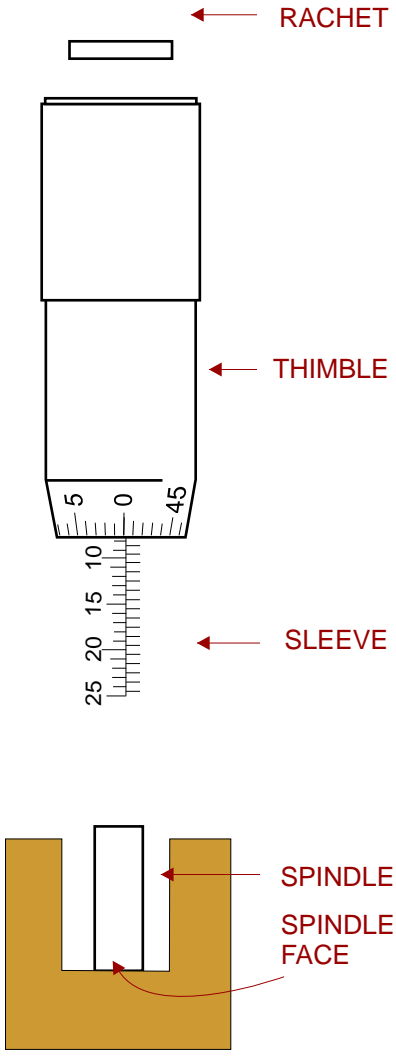

Complete the drawing of the depth gauge micrometer shown opposite. Add appropriate colour and shade.

3. Below is a description of the depth gauge micrometer and how it is used to measure the depth of a blind hole. Add the missing words to complete the paragraph.

The _____ gauge micrometer is a _____ measuring instrument, used by engineers to measure depths. Each revolution of the _____ moves the spindle face 0.5mm towards the bottom of the blind hole. The diagram below shows how the depth gauge is used. The ratchet is turned _____ until the _____ face touches the bottom of the blind hole. The scales are read in exactly the same way as the scales of a normal micrometer .

rachet clockwise spindle depth precision

4. Work out the micrometer readings on the following sheet. Include calculations / working out.

THE MICROMETER

V.Ryan © 2009 World Association of Technology Teachers

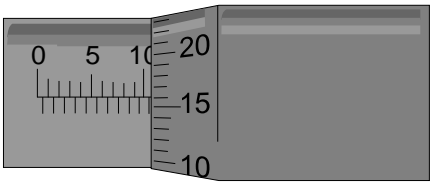

SLEEVE READS FULL mm =
SLEEVE READS ½ mm =
THIMBLE READS =
TOTAL MEASUREMENT =

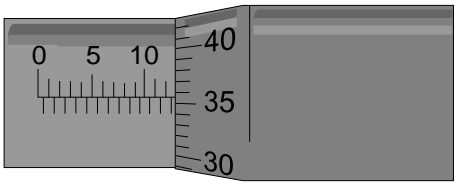

SLEEVE READS FULL mm =
SLEEVE READS ½ mm =
THIMBLE READS =
TOTAL MEASUREMENT =

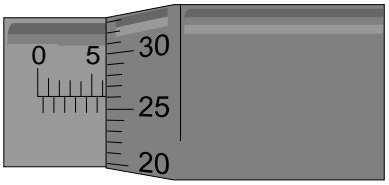

SLEEVE READS FULL mm =
SLEEVE READS ½ mm =
THIMBLE READS =
TOTAL MEASUREMENT =

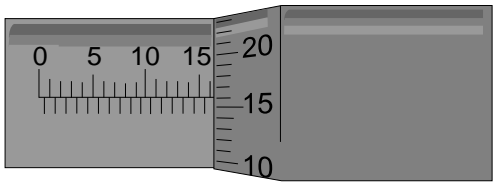

SLEEVE READS FULL mm =
SLEEVE READS ½ mm =
THIMBLE READS =
TOTAL MEASUREMENT =

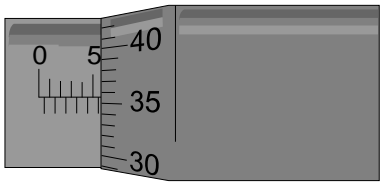

SLEEVE READS FULL mm =
SLEEVE READS ½ mm =
THIMBLE READS =
TOTAL MEASUREMENT =

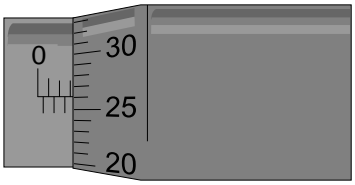

SLEEVE READS FULL mm =
SLEEVE READS ½ mm =
THIMBLE READS =
TOTAL MEASUREMENT =