CAM QUESTIONS

HELPFUL LINK: https://technologystudent.com/cams/camdex.htm

Cams can be used to change rotary motion into linear motion. Examine the cams on this page and explain how the various cam profiles, control the movement of the followers.

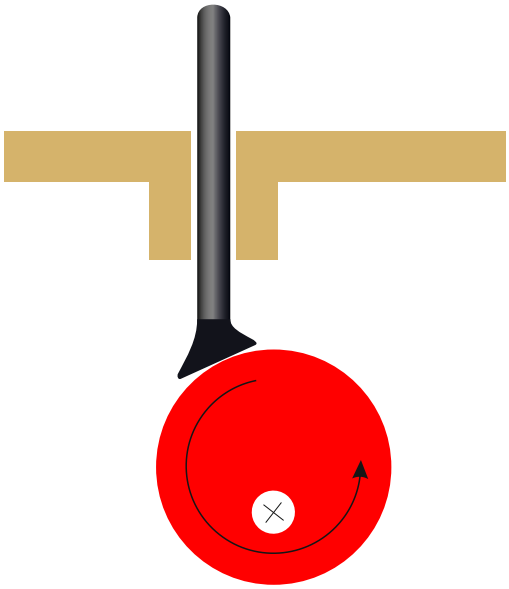

1. What is the name of this cam profile? Explain how it controls the movement of the follower. ***3 marks***

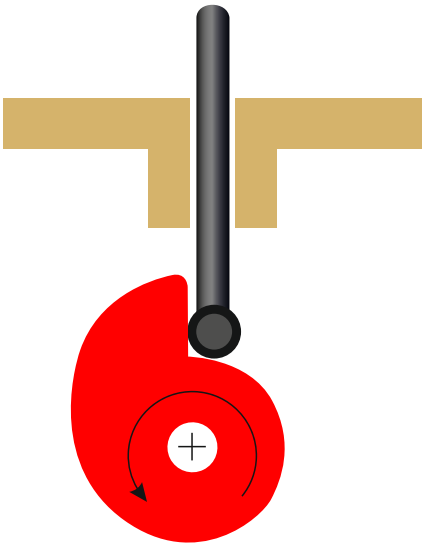

2. What is the name of this cam profile? Explain how it controls the movement of the follower. ***3 marks***

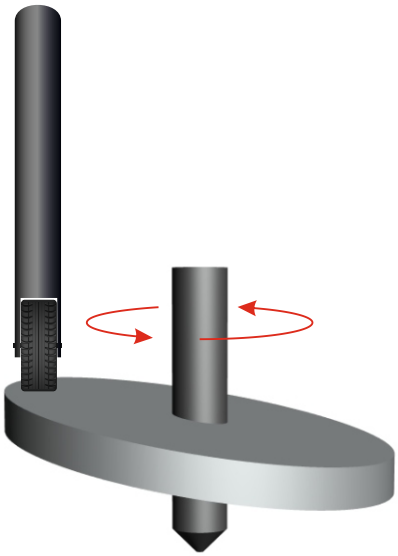

3. What is the name of this cam profile? Explain how it controls the movement of the follower. ***3 marks***

CAM QUESTIONS

HELPFUL LINK: https://technologystudent.com/cams/camdex.htm

Cams can be used to change rotary motion into linear motion. Examine the cams on this page and explain how the various cam profiles, control the movement of the followers.

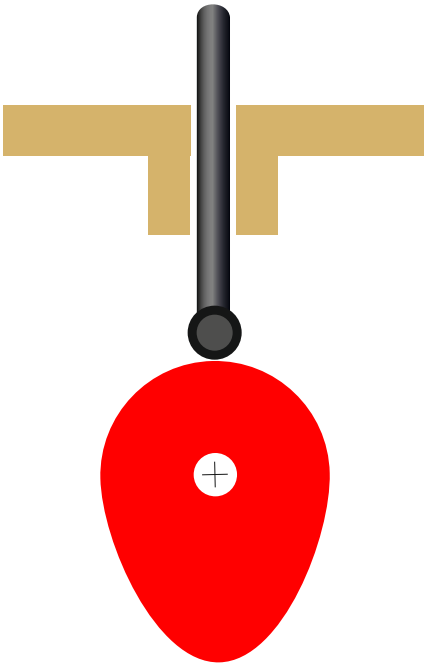

4. What is the name of this cam profile? Explain how it controls the movement of the follower. ***3 marks***

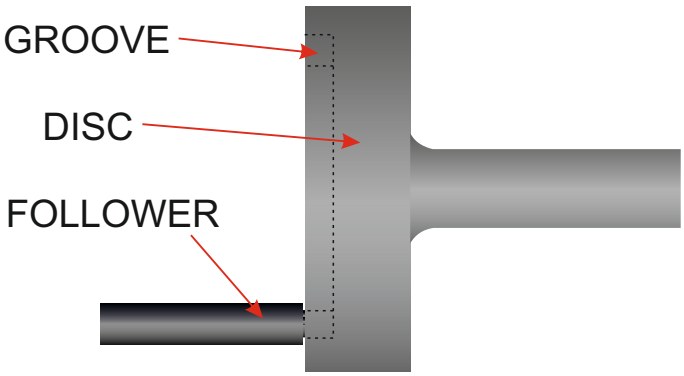

5. What is the name of this cam profile? Explain how it controls the movement of the follower. ***3 marks***

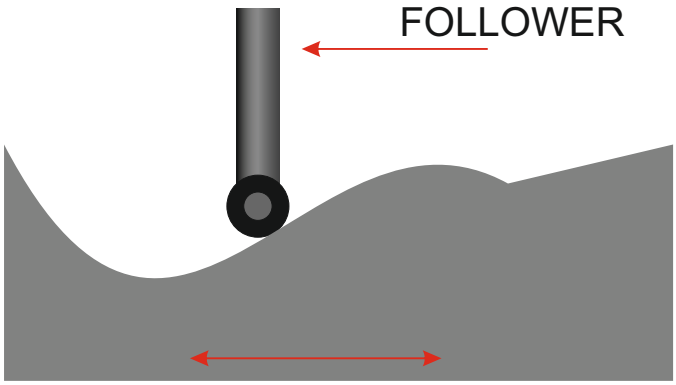

6. What is the name of this cam profile? Explain how it controls the movement of the follower. ***3 marks***